EDB Center of Excellence – Profession Development Program
教育局資訊科技卓越教學中心 – 教師專業發展活動

How To Use Tablet Computer in Secondary Mathematics Education
如何運用平板電腦於中學數學教育

Tsung Tsin College
Mr. Wu Man On, Joseph
Mr. Pong Hai Lin

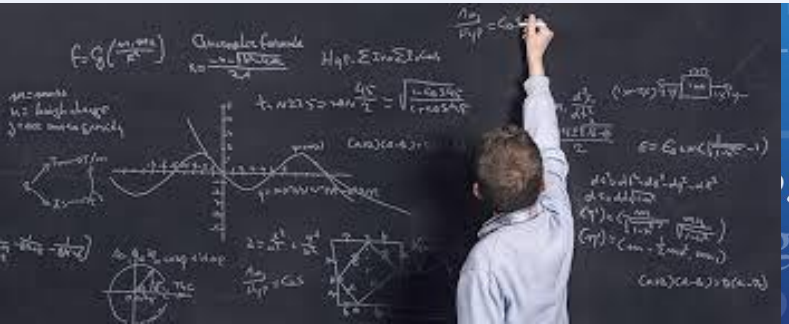

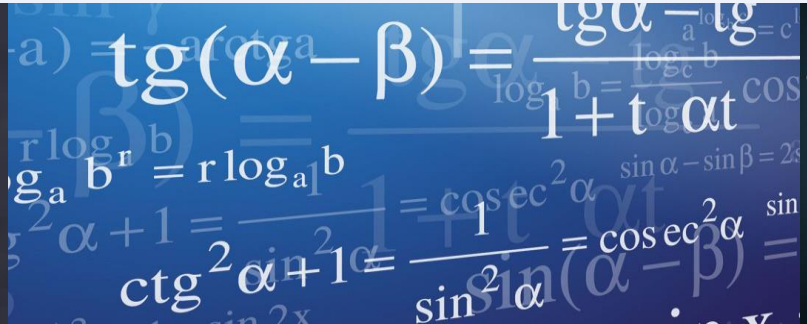

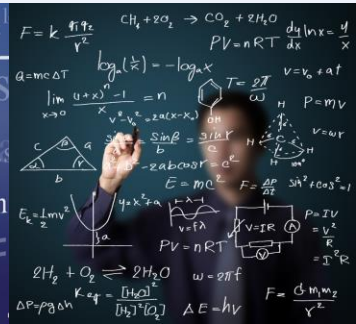

Process of Instructions

1. Concepts Teaching
2. Examples Demonstration
3. Calculation Practices
4. Feedback
5. Administration

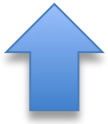

Information Technologies

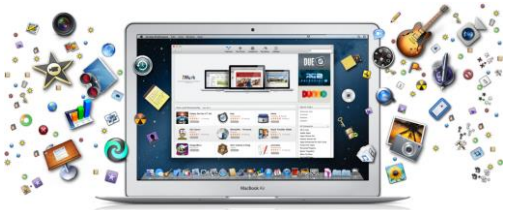

Screen Mirroring

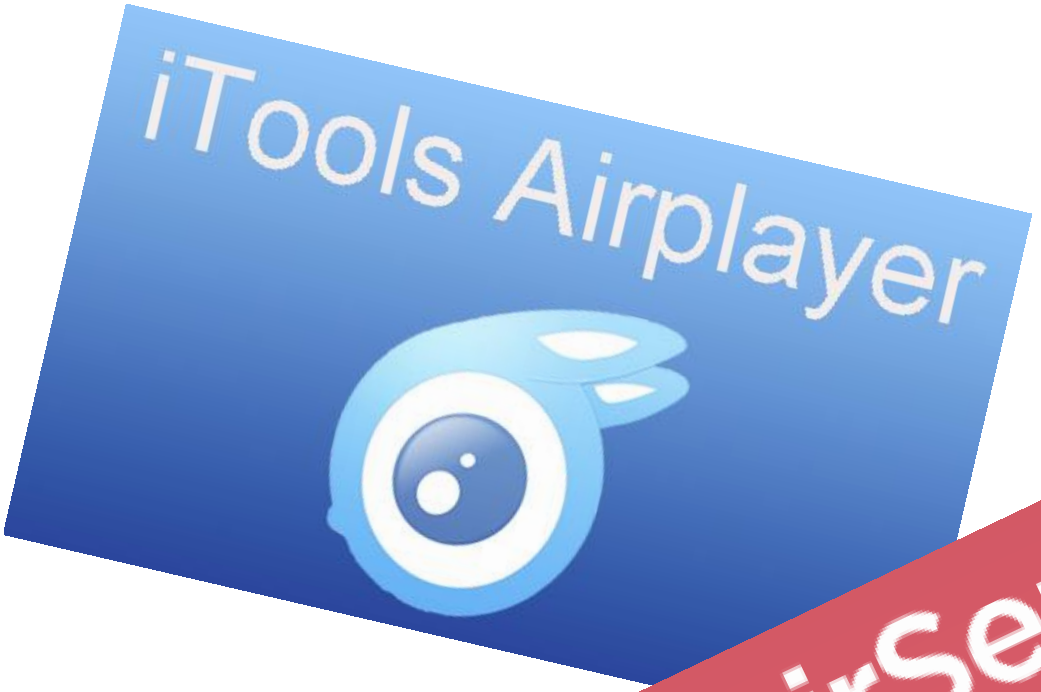

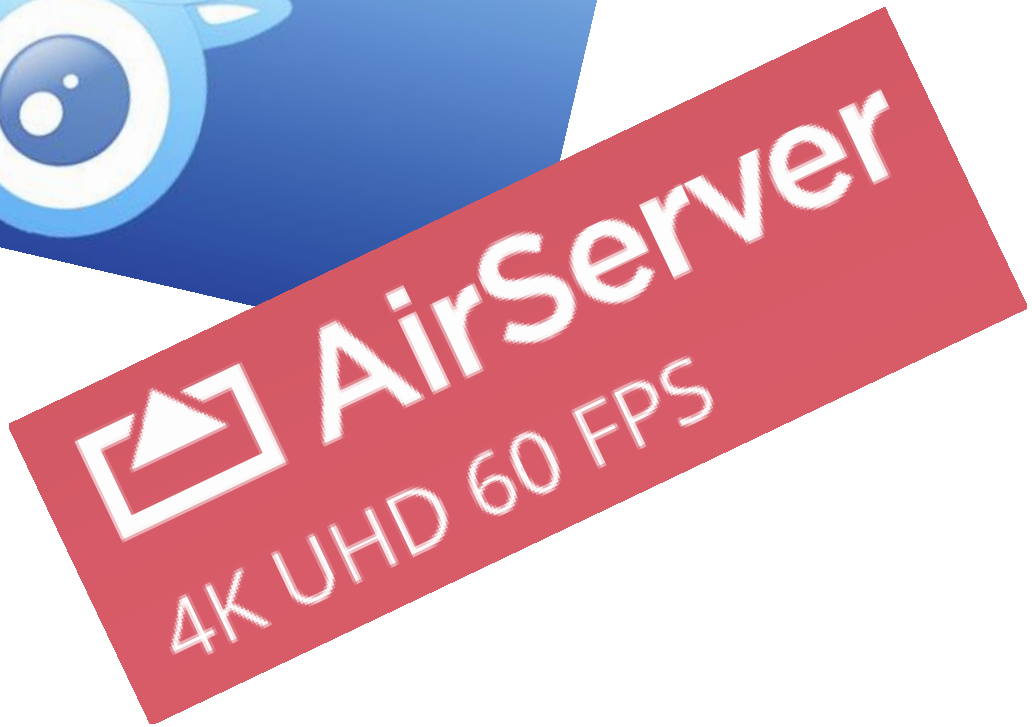

Different Strategies of IT in Education

Locational-Based Learning System

- QR Code + Google Form…

(Inquiry Based Learning)

Classroom Responses System

- NearPod
- Socrative
- Plickers…

(Interactive T&L)

Learning Management System

- Schoology
- Edmodo
- Moodle…

(Flipped Learning)

E-Text Book

- CamScanner
- Book Creator
- Publishers…

(Direct Teaching)

On-Line Learning Resources

- Google Apps
- Office 365
- HKed City…

(Self-directed Learning)

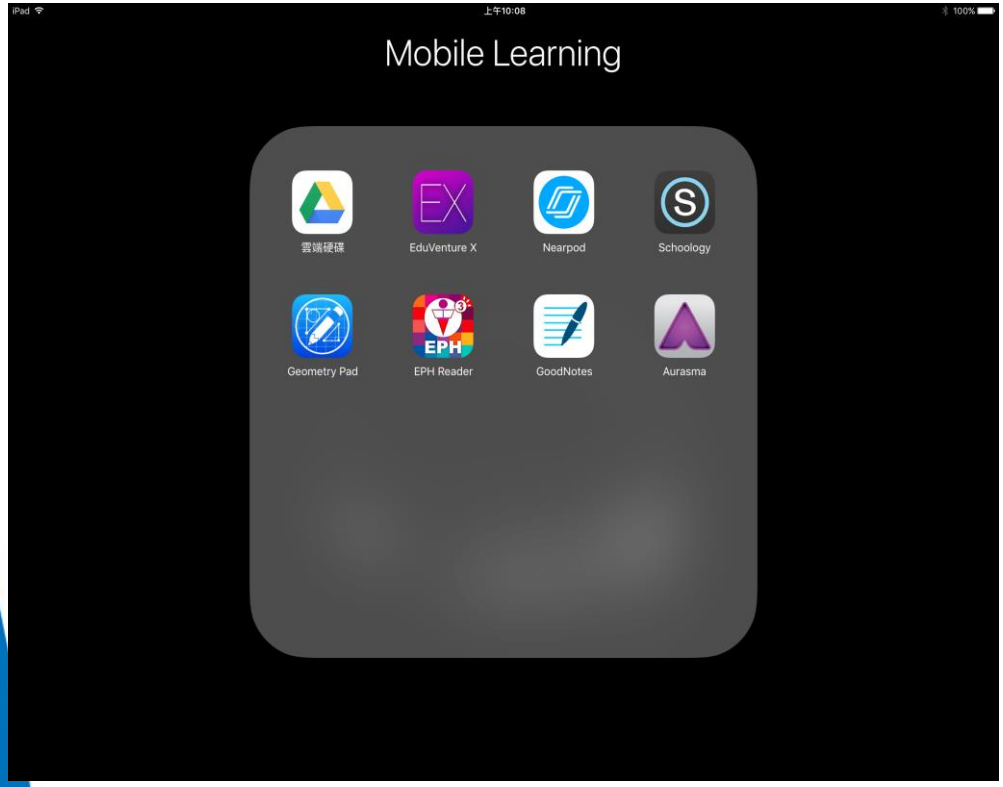

Idea Presentation Apps

- Doceri
- Explain Everything
- Popplet

(Flipped Learning)

Subject Content Apps

- GeoGebra
- Chemist
- Desmos…

(Inquiry Based Learning)

AR and VR Teaching

- Google Street View
- Aursma
- HTC Vive

(Inquiry Based Learning)

iPad 上午8:39 63%

我的雲端硬碟

Google Drive

快速存取

- angle of elevation.p... 您在过去一天内打开过
- Mathematics Shari... 您在过去一天内打开过
- S4-Ch5.pdf 您在过去一周内打开过
- angle of elevation n... 您修改过
- angle of elevation.p... 您过去打开过

資料夾

名稱

- Academic Committee
- Appraisal Form
- Caleb
- CoE
- Computer Panel
- Curriculum Reform
- EDB STEM Workshop
- EDB STE...orkshop (1)
- Form Meeting
- General
- GoodNotes Backup
- IT Committee
- Mac Desktop File
- Maths Panel
- My first g...responses)
- my first g...responses)
- Others Files
- PDF Photos App
- School Praise Team
- Socrative Reports
- Software
- Staff Meeting
- STEM Cur...ommittee
- Students Mark
- Students Name List
- TTC Innopod
- ZZZFamily Photos
- 信仰分享
- 學校發展小組
- 崇真書院升中宣傳
- 新媒體資...技素養計劃

檔案

- BKA_ch4_con_e.doc
- BKA_ch4_con_e.pdf
- Compoun...erest.docx
- Compoun...nterest.pdf
- factor theorem 1.docx
- factor theorem 1.pdf

Write On PDF

＋ 類別

未分類

S3 mathematics

S4 mathematics

垃圾桶

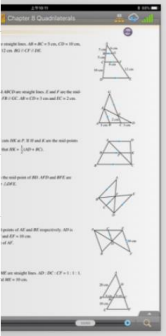

mage (5)
日 上午10:51

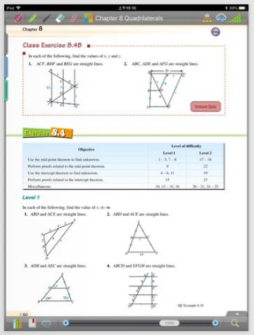

Image (4)
昨日 上午10:43

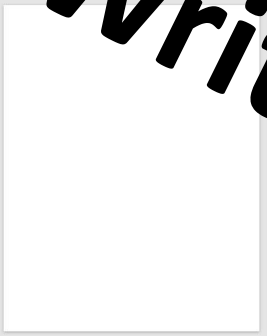

Image (3)
昨日 上午10:15

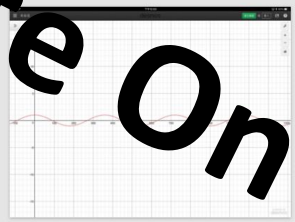

Image (2)
昨日 上午9:12

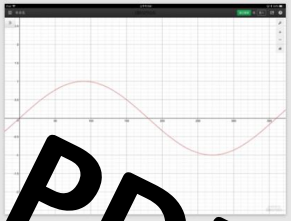

Image
2018年3月2日 上午11:55

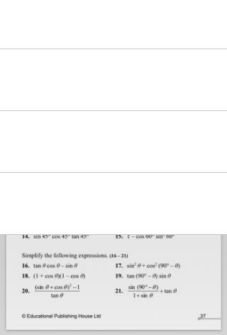

BkB_ch06_con_e
2018年3月2日 上午8:54

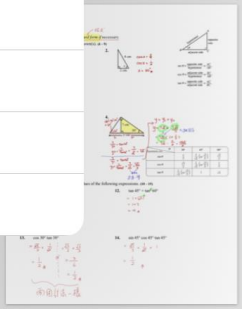

Chapter 6 Trigonometry warmup exercise
2018年2月28日 下午12:31

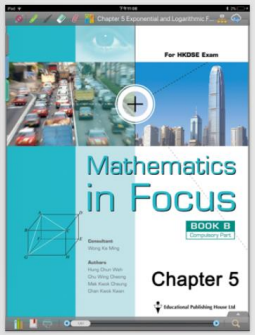

S4-Ch5
2018年2月26日 下午12:28

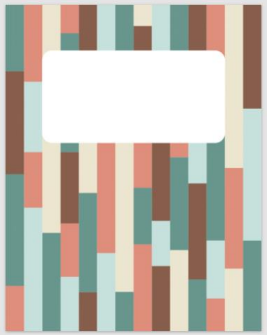

筆記本 (5)
2018年1月18日 上午10:45

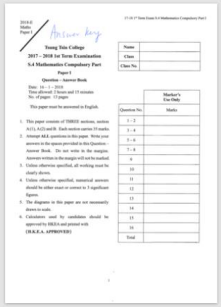

math1718 S4 1ST EXAM P1(answer)
2018年1月18日 上午9:31

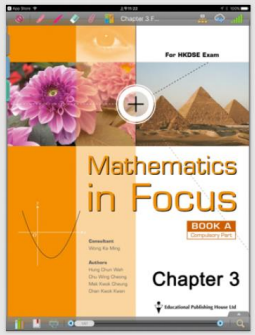

S4 Chapter 3
2018年1月15日 下午3:43

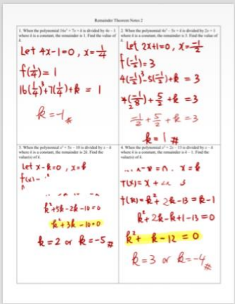

Remainder Theorem Notes 2
2018年1月15日 下午3:40

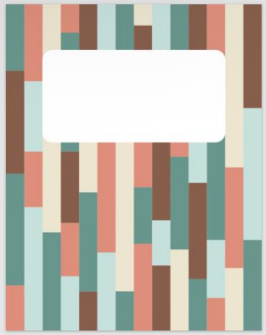

筆記本 (4)
2018年1月15日 下午3:33

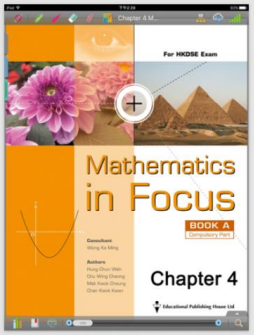

S4 Chapter 5 (2)
2018年1月10日 下年3:31

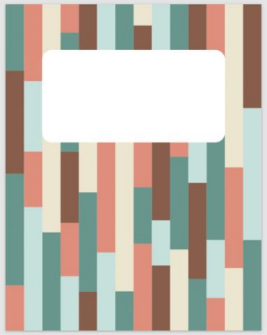

筆記本 (3)
2017年12月20日 上午11:46

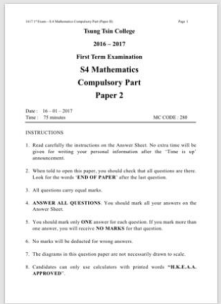

MATH_1617_S4_EXAM1_P2_QUESTION_AND_ANSWER
2017年12月12日 上午11:24

新檔案 2620171128083620235
2017年12月8日 下午2:34

iPad 上午8:36 63%

(a) $\log(x+2) - \log(x+1) = \log 3$

$$\log \frac{x+2}{x+1} = \log 3$$

$$\frac{x+2}{x+1} = 3$$

$$x + 2 = 3x + 3$$

$$2x = -1$$

$$x = \underline{\underline{-\frac{1}{2}}}$$

iPad 上午8:53 63%

我的文檔

Making PDF File

我的文檔 (34)

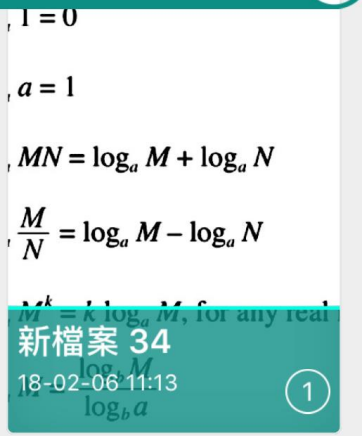

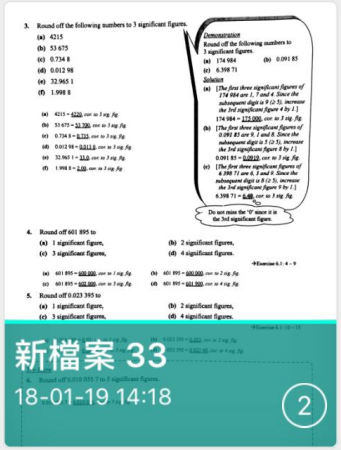

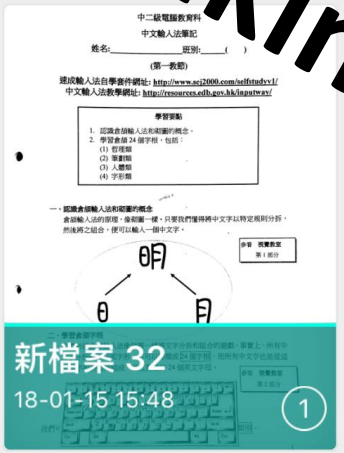

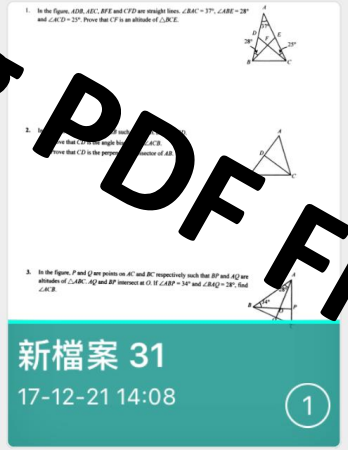

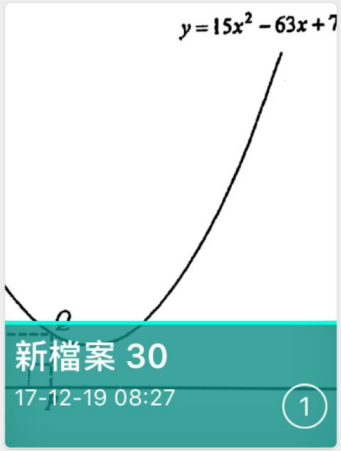

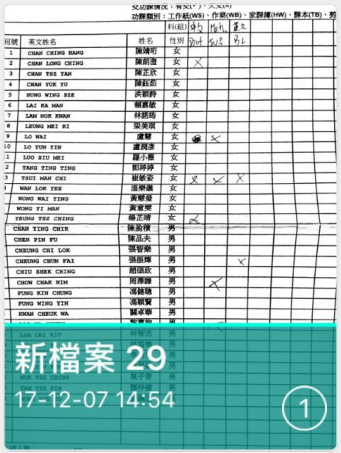

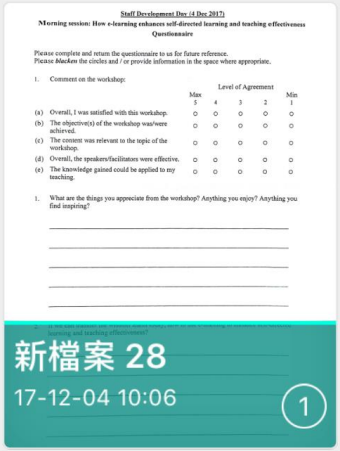

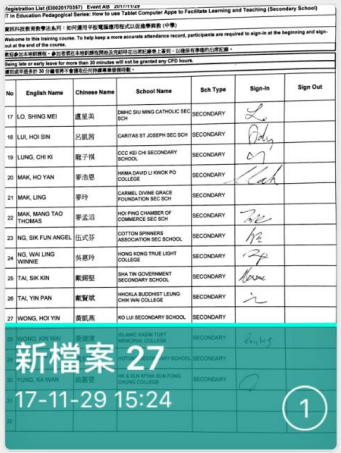

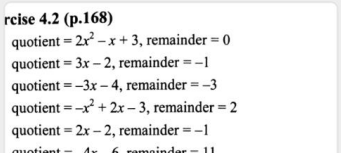

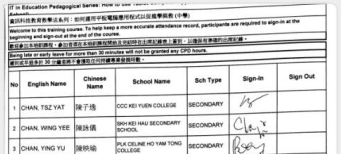

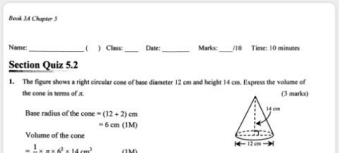

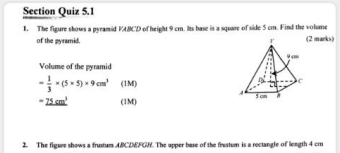

搜尋 上午9:54 68%

Parabolas: Vertex Form

desmos 建立帳號 或 登入

已開啟 'Parabolas: Vertex Form' Press CMD+Z to undo. 復原

1 $y = a(x-h)^2 + k$

2 $a = 1$

−10 10

3 $h = 1$

−10 10

4 $k = 0$

−10 10

5 (h, k)

Label

6

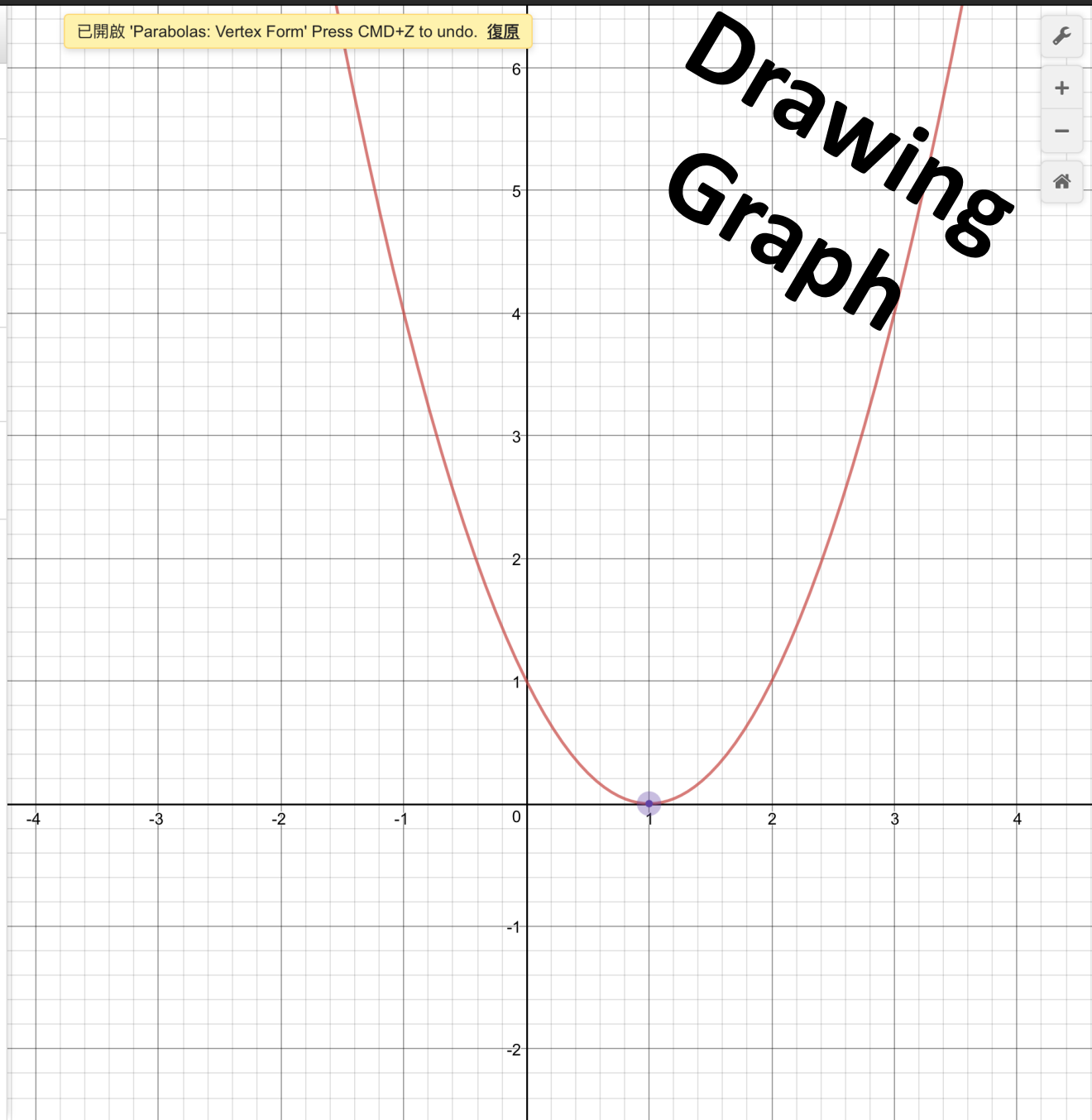

powered by desmos

Helpful Tools

Rotational Symmetry of Cube

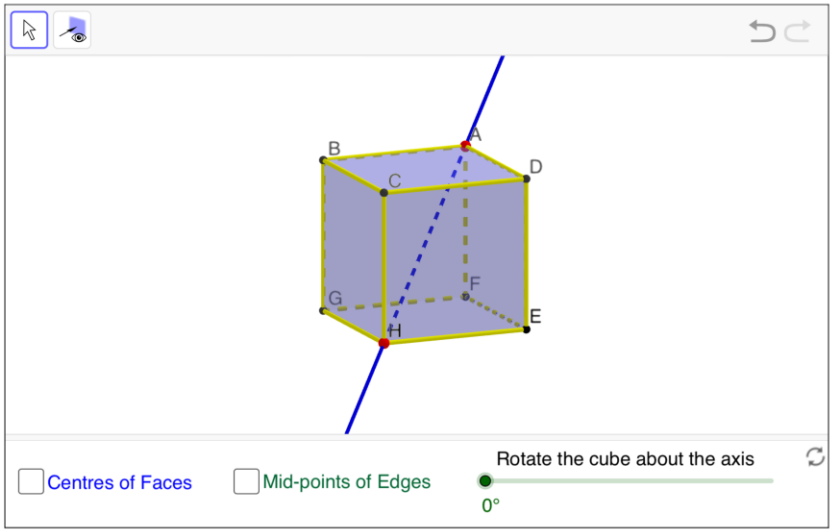

Drag the red points on the top and the bottom of the cube to investigate its rotational symmetry.

3D Nets

Edward Knote

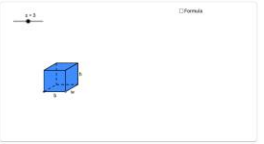

Nets of 3d figures

Table of Contents

1. **Cylinder and Prism**
   1. Net of a Cube
   2. Nets of the Cube
   3. Net of Hexagonal Prism
   4. 11 Nets of the Cube
   5. Net of a Cylinder
   6. Net of a Cylinder
2. **Pyramids and cones**
   1. Rectangular Pyramid
   2. Net of a Square Pyramid
   3. Net of a Cone
   4. Net of a Cone
3. **Platonic Solids**
   1. Nets of Tetrahedron
   2. Net of an Octaherdron
   3. Another Net of Dodecahedron
   4. Net of Dodecahedron
   5. Net of Icosahedron

3D Nets

1. Cylinder and Prism
2. Pyramids and cones
3. Platonic Solids

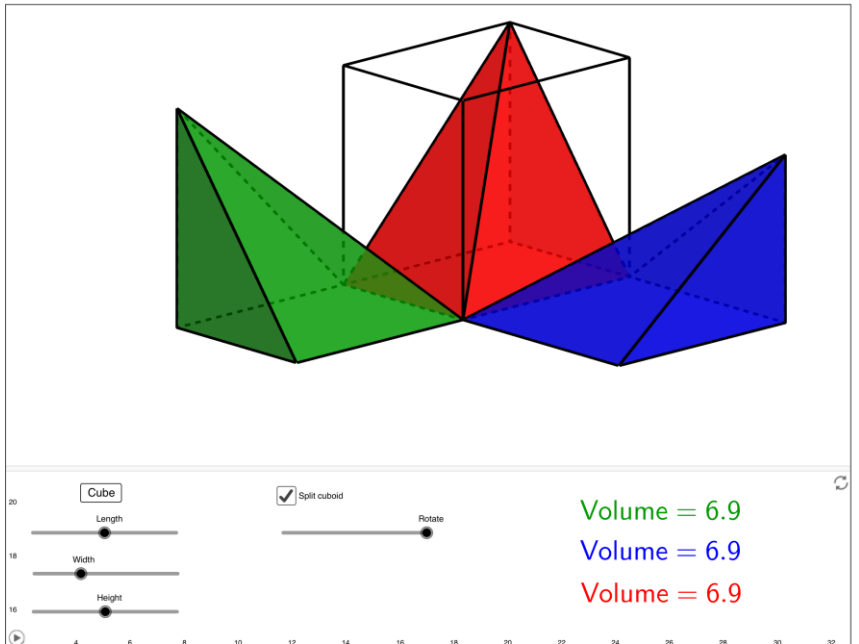

Demonstration that any cuboid can be split into three pyramids of any volume.

Net of a Cone

Nets of Solids

1. Net of a Square Pyramid
2. Net of a Cone
3. Classic net of the cube
4. Triangular Prism Net
5. Net of a Cylinder
6. Net for a Rectangular Prism
7.

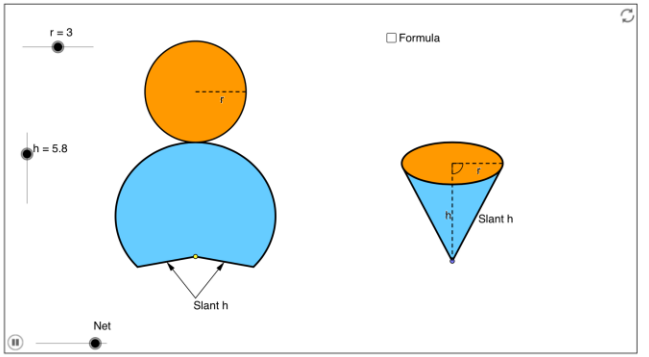

Net of a Cone

GeoGebra – GeoGebra Materials Team

搜尋
上午10:07
69%
工作簿

Geometry

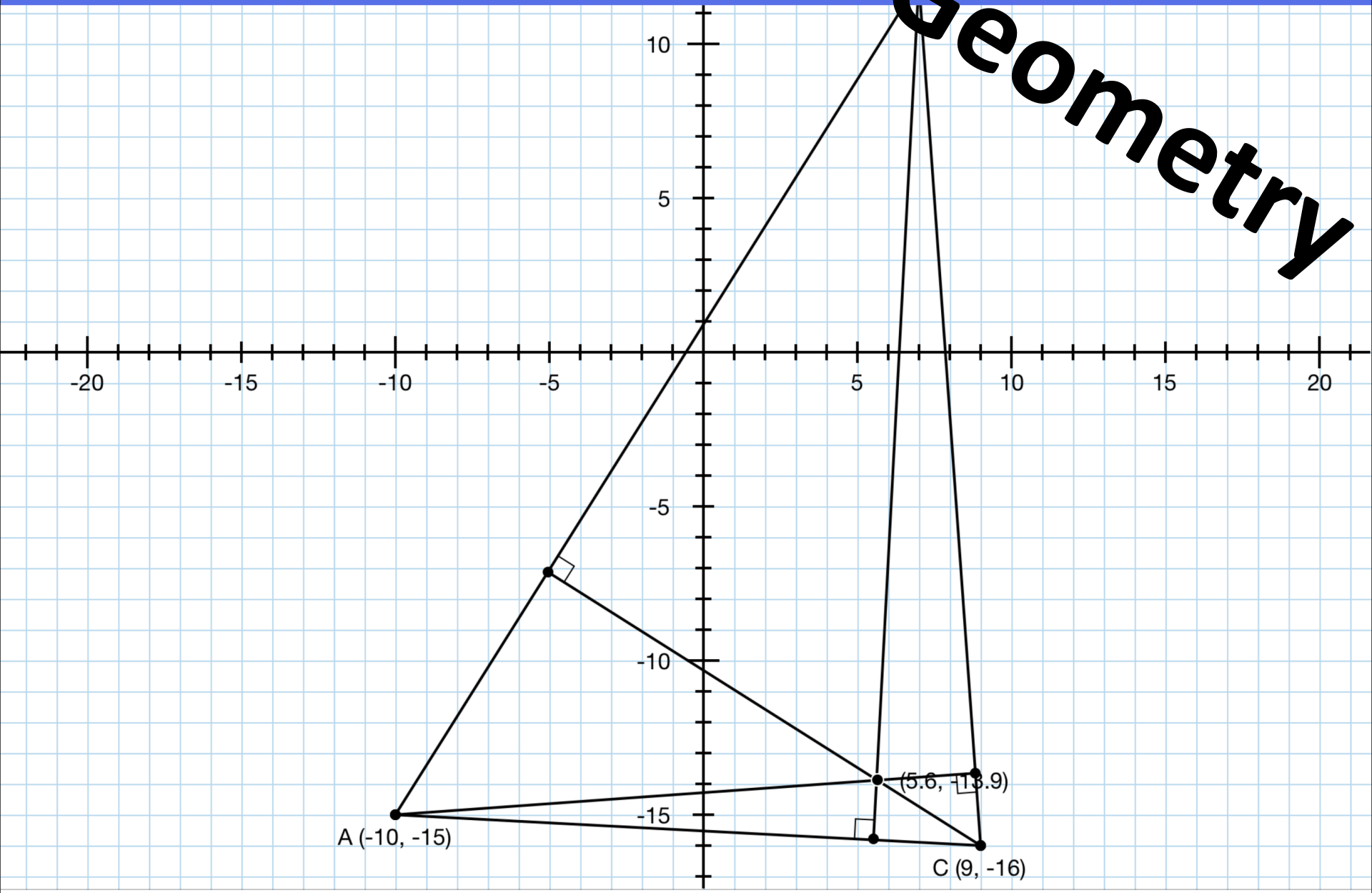

搜尋 上午9:21 65%

+ New

My Library

Sort: AZ

Search my lessons

Learning Assessment

test2
by Yam Nam, William ttc…
Oct 23, 2017 2 Mb

Inequality
by Yam Nam, William ttc…
Oct 23, 2017 1 Mb

Section Quiz 2.1
by Yam Nam, William ttc…
Jun 27, 2017 1 Mb

Symmetry and Tra…
by Yam Nam, William ttc…
Apr 6, 2017 6 Mb

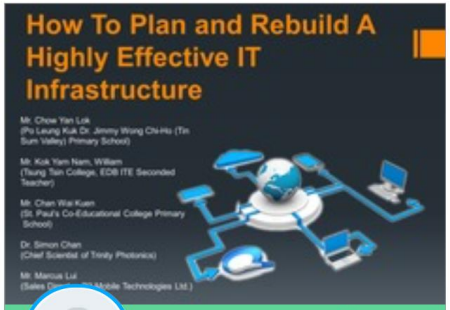

Unsaved

test
by Yam Nam, William ttc…
Mar 30, 2017 3 Mb

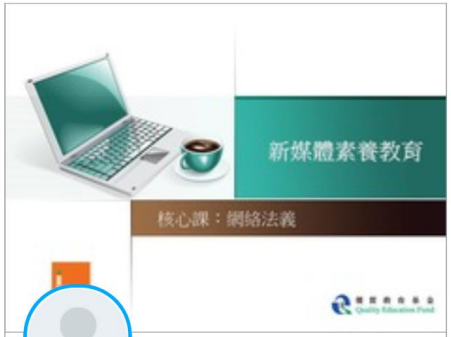

網絡法義
by benetwise MCC
Feb 14, 2017 6 Mb

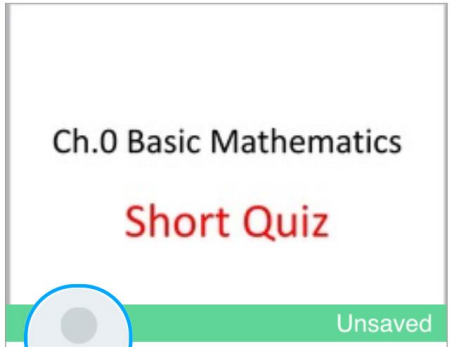

Unsaved

Directed Number…
by Yam Nam, William ttc…
Jan 12, 2017 6 Mb

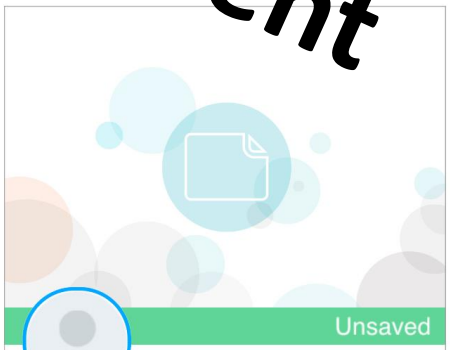

Unsaved

Untitled Lesson
by Yam Nam, William ttc…
Jan 12, 2017 0 Mb

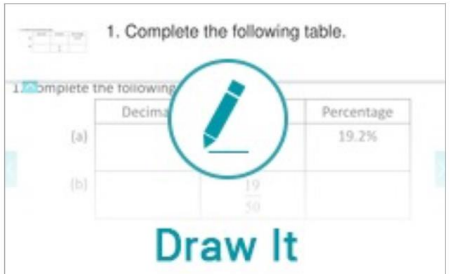

Percentage Revisi…
by Yam Nam, William ttc…
Mar 9, 2016 1 Mb

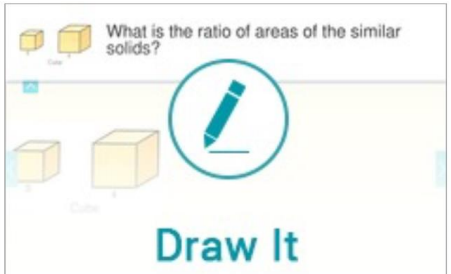

Similar Solids
by Yam Nam, William ttc…
Dec 9, 2015 1 Mb

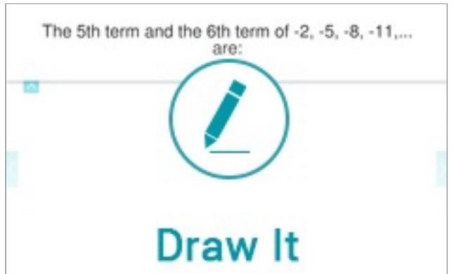

Sequence
by Yam Nam, William ttc…
Oct 14, 2015 0 Mb

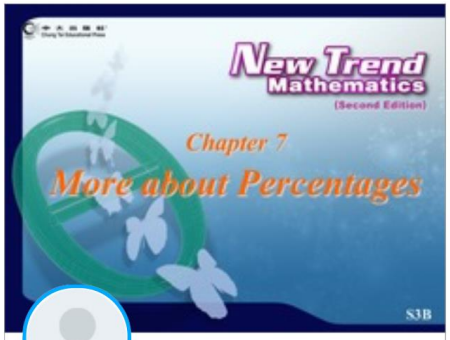

S3 Chapter 7
by Yam Nam, William ttc…
Oct 5, 2015 2 Mb

TTC2017

Menu

1 of 6

TEAM BLUE

Have Some Fun In The Lesson

Question 1

Which of the following is smaller than –5.3?

A. –5

B. $-5\frac{1}{4}$

C. $-5\frac{1}{3}$

D. 0

zoom

A A

B B

C C

D D

SUBMIT ANSWER

Materials
Updates
Gradebook
Attendance
Members

1718 4A Mathematics: 2017-2018 Academic Year

Tsung Tsin College

Upcoming

Find a place to store the learning resources

All Materials

- Chapter 1 Quadratic Equations in One Unknown (I)
  - Text Book Exercise Detail...
  - Teaching Videos
  - Notes and WorkSheets
  - Text Book PDF
- Chapter 2 Quadratic Equations in One Unknown (II)
  9/19/17 12:00a
  - E-Book
    9/19/17 12:00a
  - Class Notes
    9/19/17 12:00a
- Chapter 3 Functions and Graphs
  11/07/17 12:00a
  - E-book
  - ClassNotes
- Chapter 5 Exponential and Logarithmic Functions
  - EBook
  - Teaching Videos

MATHSPACE

Class 1617 4A | Planner | Mastery | Curriculum | Grades | Admin | ?

Self-directed Learning

Choose Topic and Subtopic

Search Subtopics

Curriculum: HK Secondary S4-S5 Compul

Topic: Number and Algebra Review

Subtopic: Mixed questions on whole nu

Mixed questions on whole numbers

Questions | Outcomes

Create Task | Print Preview

Evaluate 2^5

Consider 68 and 12.

Evaluate $\frac{3^5}{3^2}$.

Dave can mash 3 potatoes in 6 minutes.

Sophia is splitting a number of students into groups for a treasure hunt. She has 25 boys and 35 girls and doesn't want any boys or girls left out.

Mae can iron 2 shirts in 8 minutes and squeeze 10 oranges in 30 minutes.

Evaluate $(-3)^4 \times (-5)^2$

Evaluate $44 - 17$

Evaluate $976 - 133$

Evaluate $283 + 931$

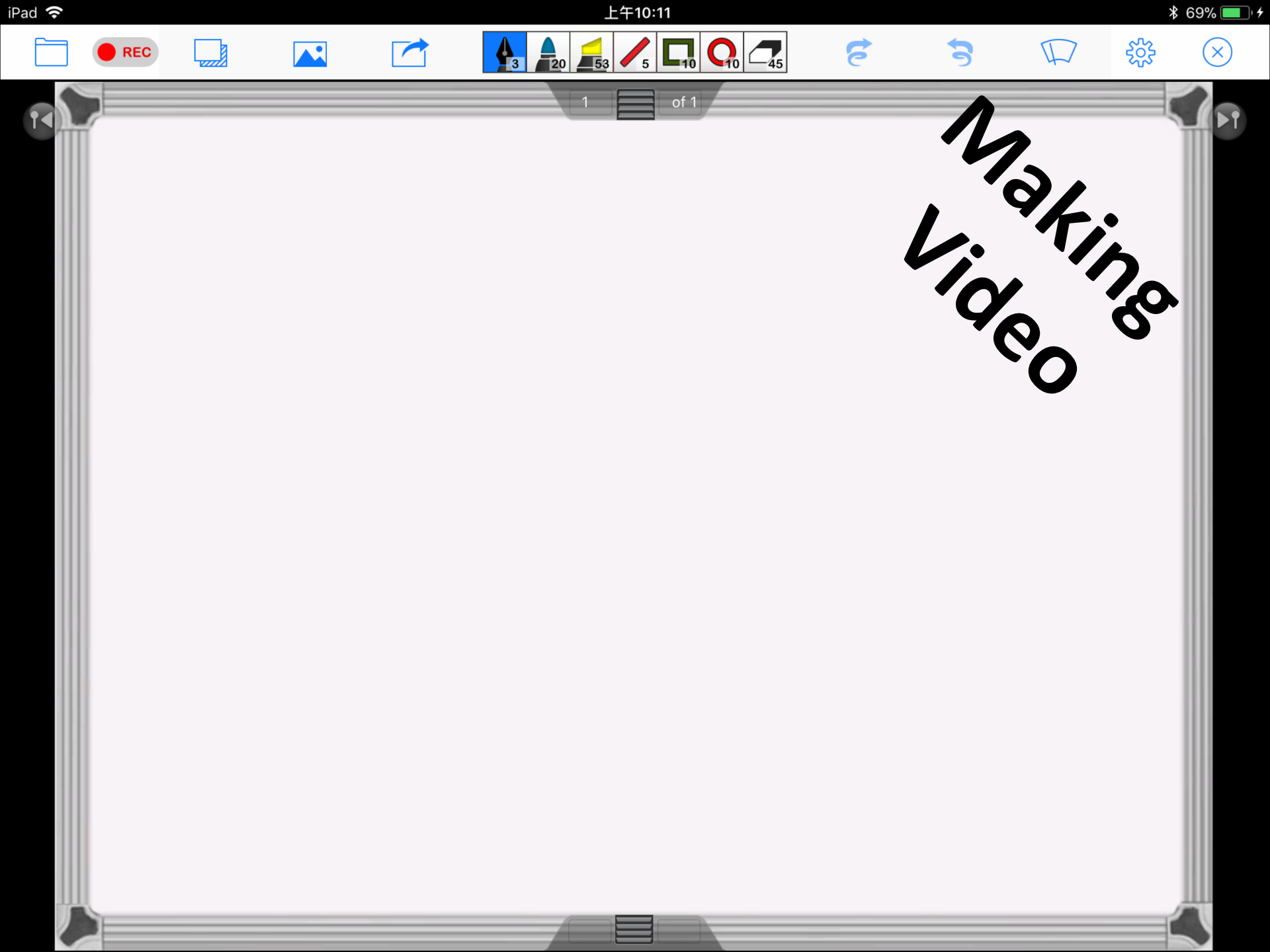

Evaluate $67 + 88$

iPad
上午10:11
69%
REC
3
20
53
5
10
10
45
1
of 1
Making
Video

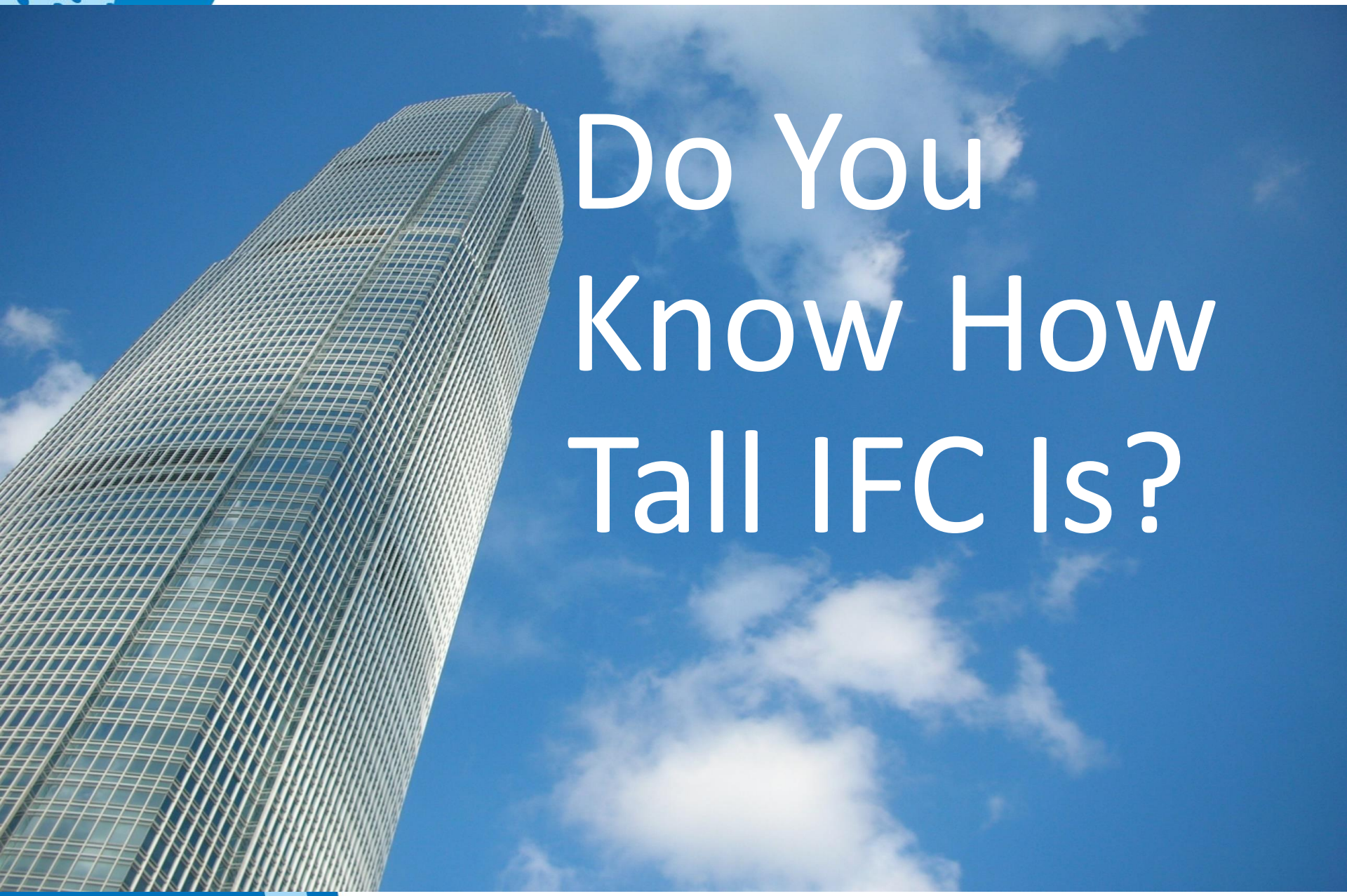

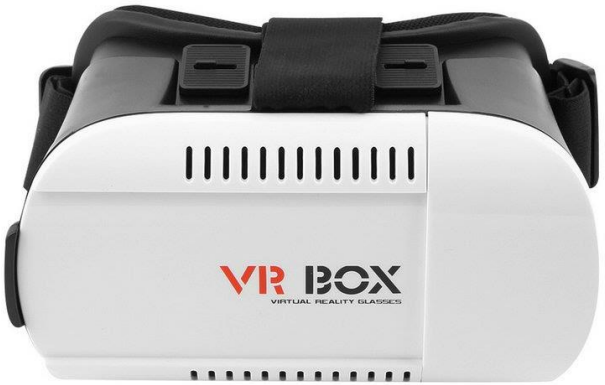

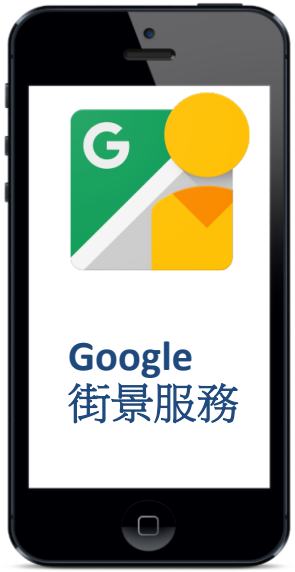

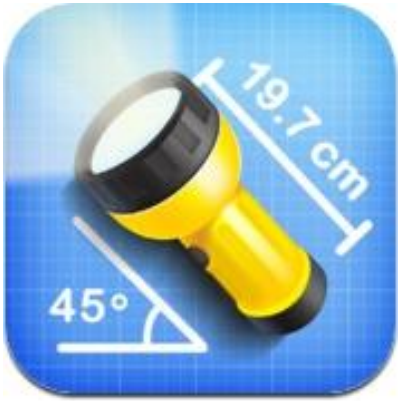

Do You
Know How
Tall IFC Is?

我的手電和尺

Virtual Reality

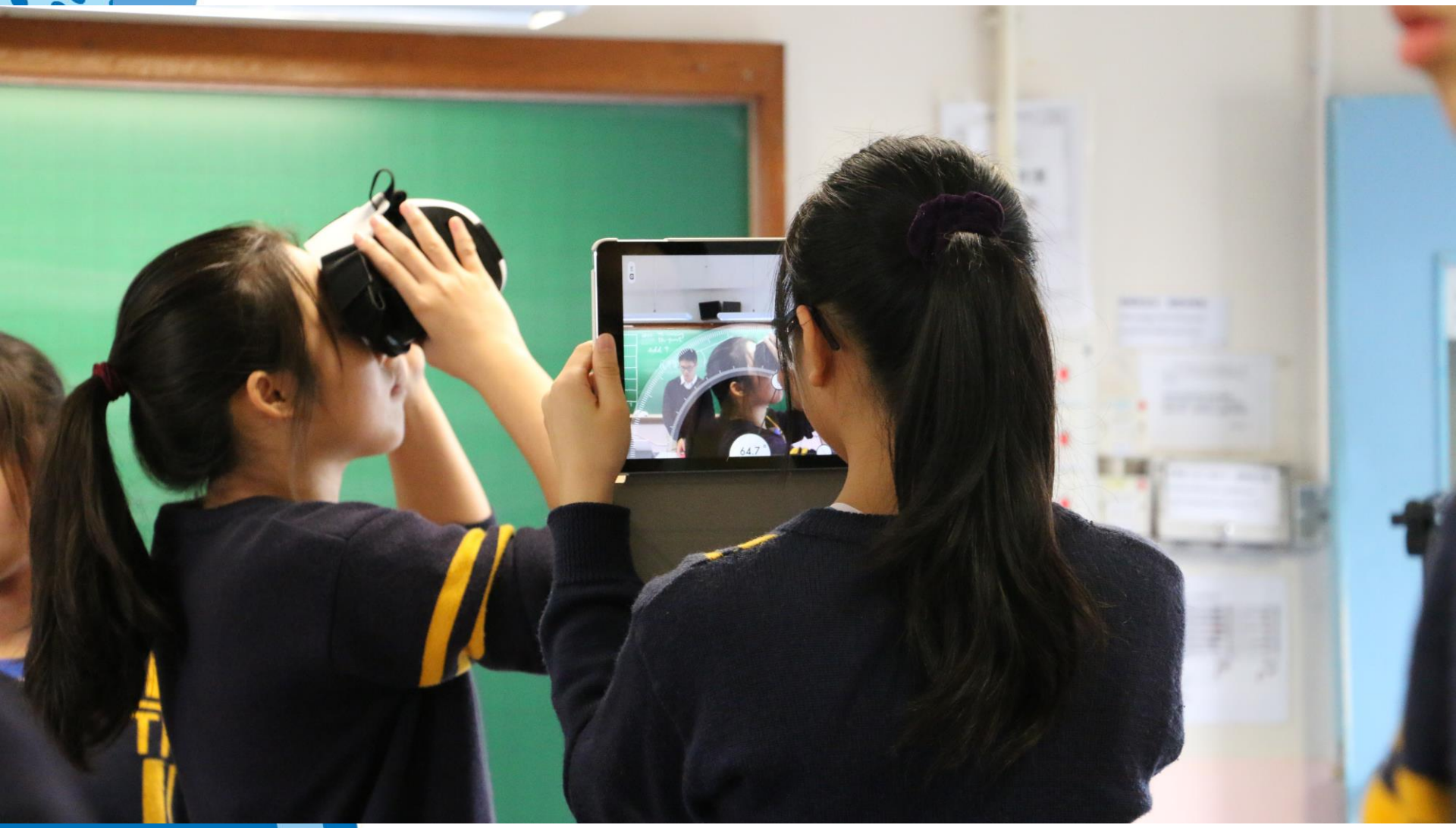

iPad 上午10:47 69%
angle of elevation note.pdf

Angle of Elevation and Depression 仰角和俯角

A. Classroom Activity (Calculation the height of IFC):

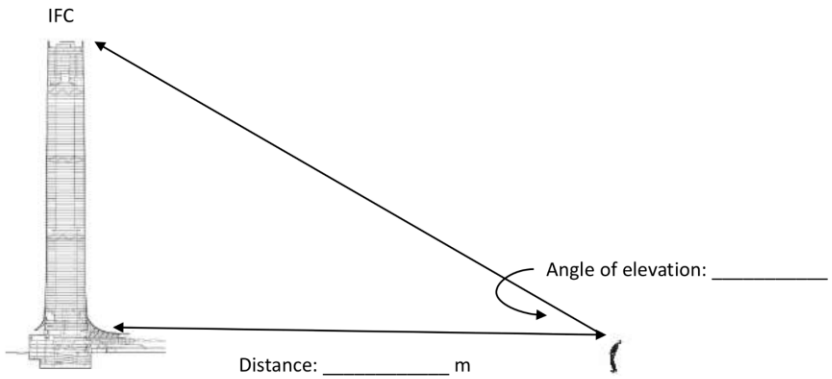

1. Calculate the height of IFC. (Give your answer correct to nearest m)

2. What causes your calculation error?

   a. _____

   b. _____

   c. _____

Mathematics Orienteering

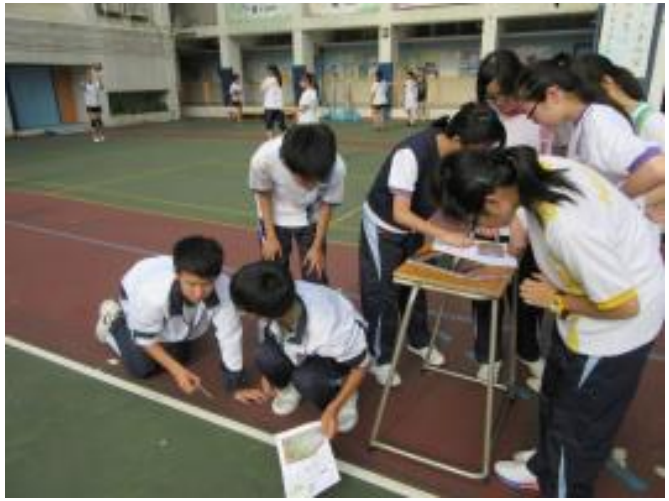

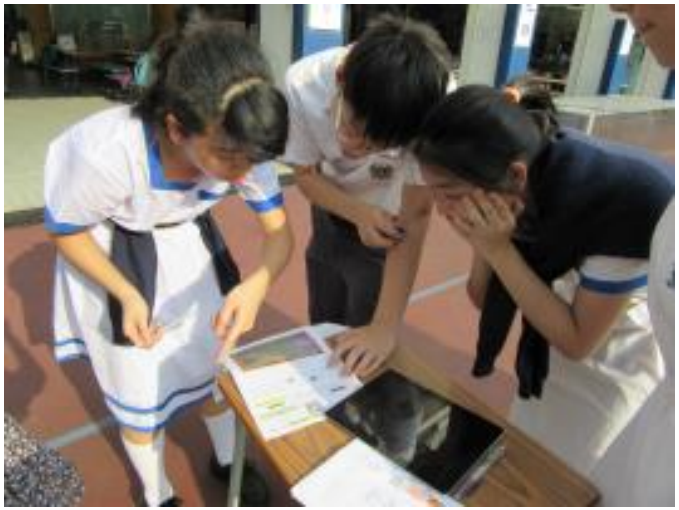

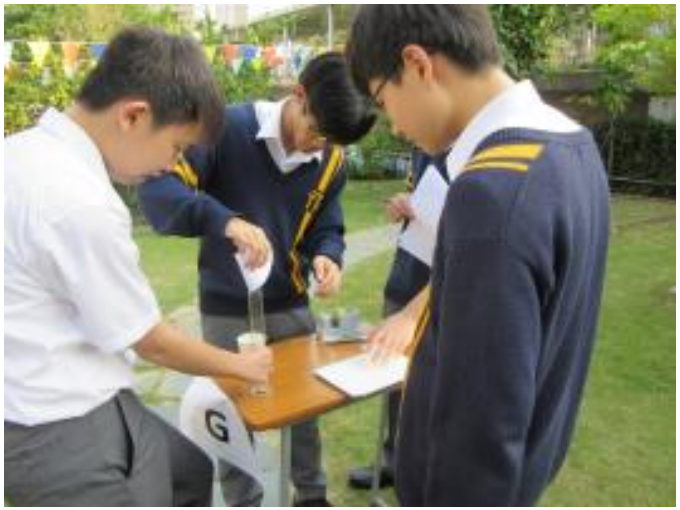

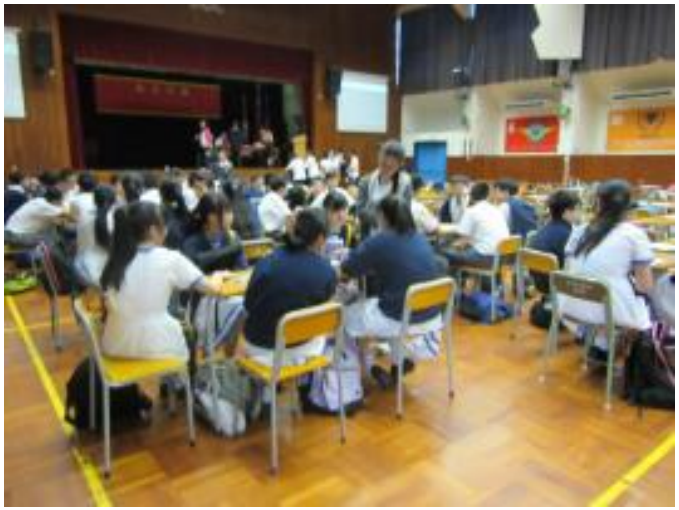

EDB Centre of Excellence
教育局資訊科技卓越教學中心

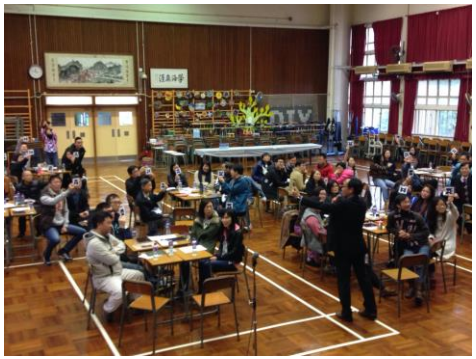

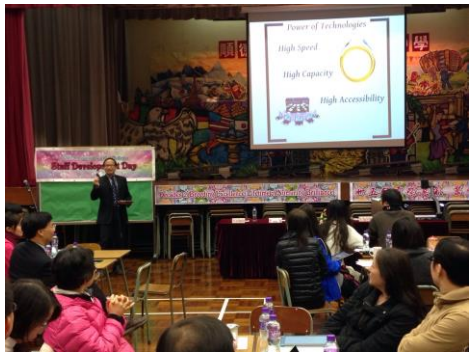

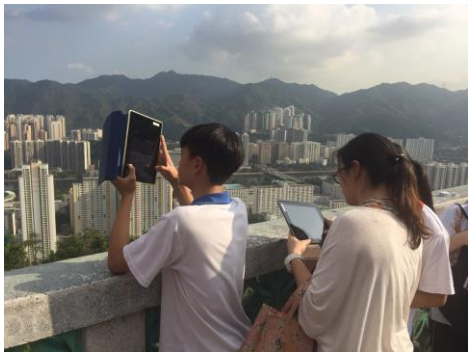

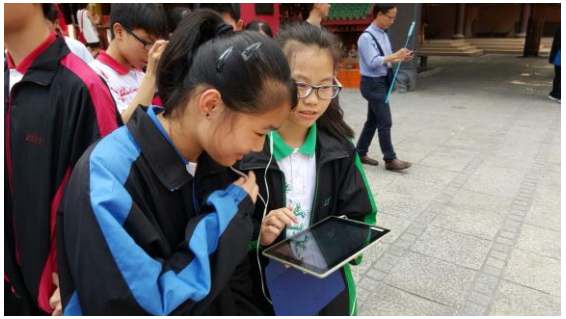

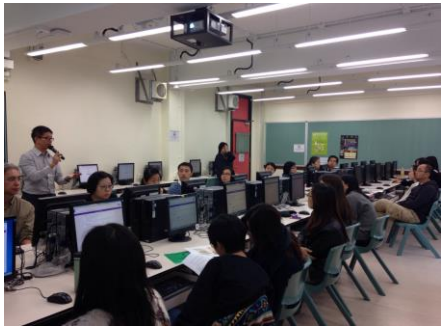

Tsung Tsin College
崇真書院